Geometry

ID: 1

Name_____

Angle construction--LAB 2

Date_____ Period____

Construct a copy of each angle given.

1)

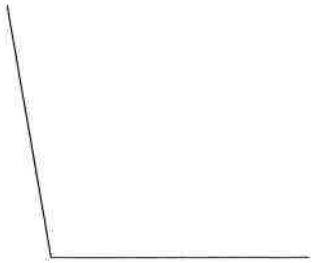

2)

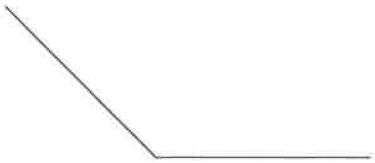

© 2014 Kuta Software LLC. All rights reserved. Made with Infinite Geometry.

Worksheet by Kuta Software LLC

3)

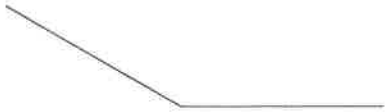

4)

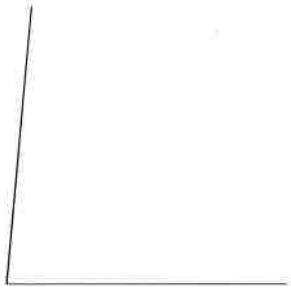

5)

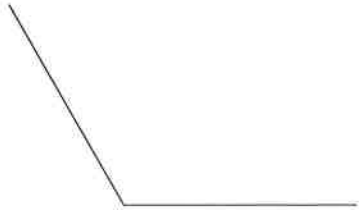

© 2014 Kuta Software LLC. All rights reserved. Made with Infinite Geometry.

Worksheet by Kuta Software LLC